Name _____ Date _____

Measure the length of each object's picture with your cubes.

Complete the statements below.

1.

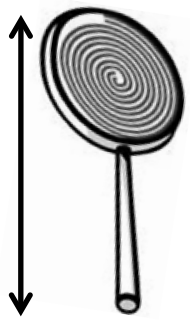

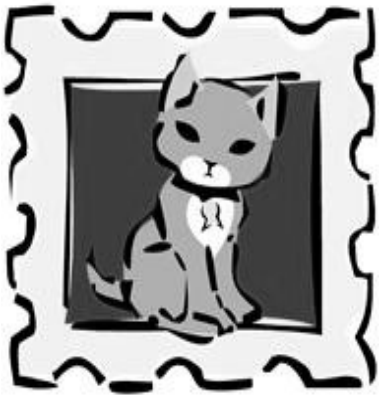

The lollipop is _____ centimeter cubes long.

2.

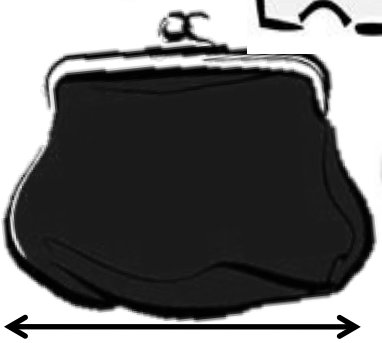

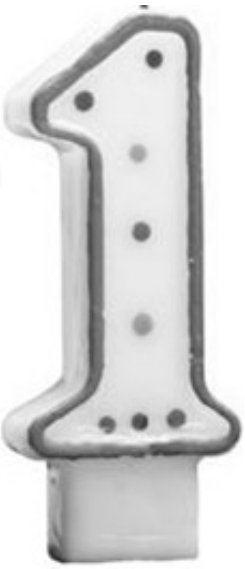

The stamp is _____ centimeter cubes long.

3. The purse is _____ centimeter cubes long.

4.

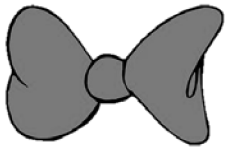

The candle is _____ centimeter cubes long.

5.

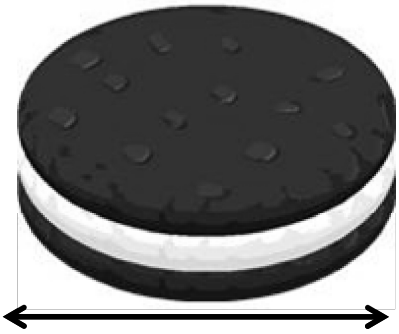

The bow is _____ centimeter cubes long.

6.

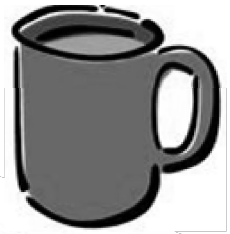

The cookie is _____ centimeter cubes long.

7.

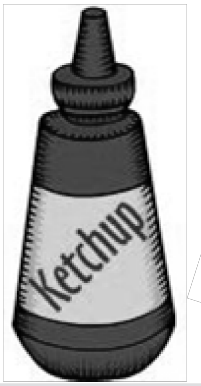

The mug is _____ centimeter cubes long.

8.

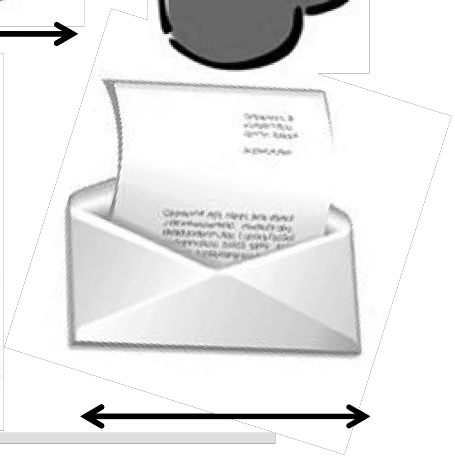

The ketchup is about _____ centimeter cubes long.

9. The envelope is about _____ centimeter cubes long.

© 2013 Common Core, Inc. Some rights reserved. commoncore.org
This work is licensed under a Creative Commons Attribution-NonCommercial-ShareAlike 3.0 Unported License.

10. Circle the picture that shows the correct way to measure.

A

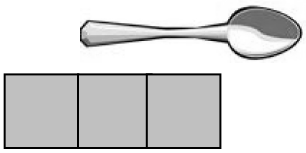

3 centimeter cubes

B

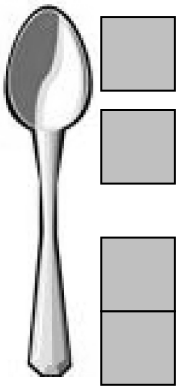

4 centimeter cubes

C

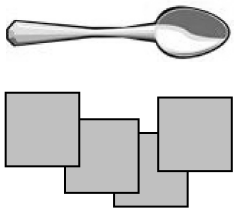

4 centimeter cubes

D

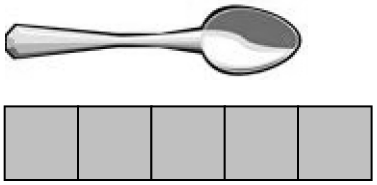

4 centimeter cubes

Explain what is wrong with the measurements for the pictures you did NOT circle.

© 2013 Common Core, Inc. Some rights reserved. commoncore.org
This work is licensed under a Creative Commons Attribution-NonCommercial-ShareAlike 3.0 Unported License.